Name _____ Date _____ Class _____

LESSON 6-7

Homework and Practice

Line Graphs

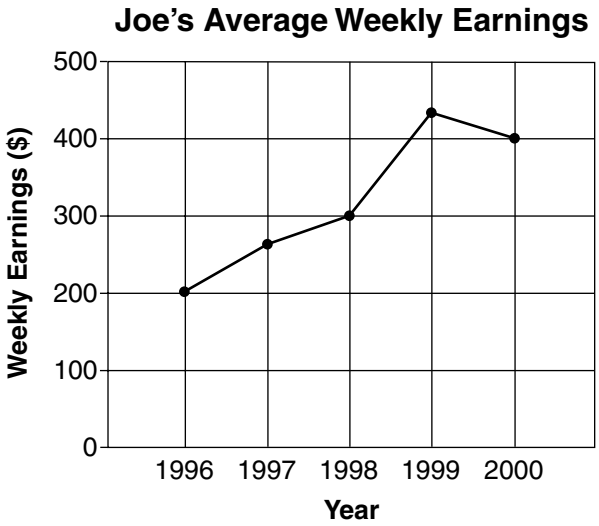

Use the line graph to answer each question.

1. In which year were Joe's average weekly earnings the lowest? the highest?

_____

2. In general, how did Joe's average weekly earnings change between 1996 and 2000?

_____

_____

_____

3. In which year did Joe earn about $250 a week?

_____

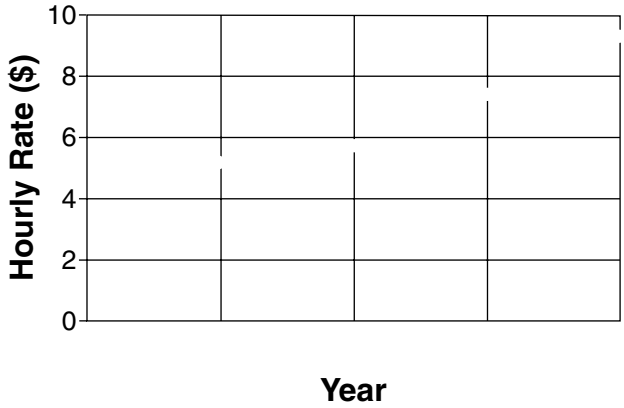

Use the given data to make a line graph and answer each question.

Juan's Hourly Wages	
Year	**Hourly Rate**
1998	$5.15
1999	$5.69
2000	$7.39
2001	$9.23

4. Between which two years shown on the graph did Juan's hourly wage change the least?

_____

5. How has Juan's hourly wage changed since1998?

_____

Copyright © by Holt, Rinehart and Winston.
All rights reserved.